5. Observe the following table and draw a bar graph on it.

Table : 4 **Some Comparative data of Select States**

State	IMR per 1000 (2006)	Literacy rate (%) (2011)	Net Attendance Rate (2006)
Punjab	42	77	76
Himachal Pradesh	36	84	90
Bihar	62	64	56

2. Read the following table and answer the below questions.

Table 5 **Some data regarding India and its neighbours for 2013**

Country	Per Capita Income in $	Life expectancy at birth (Years)	Average years of schooling	Expected years of schooling	Human Development Index (HDI) rank in the world
Sri Lanka	5170	75.1	9.3	12.7	92
India	3285	65.8	4.4	10.7	136
Pakistan	2566	65.7	4.9	7.3	146
Myanmar	1817	65.7	3.9	9.4	149
Bangladesh	1785	69.2	4.8	8.1	146
Nepal	1137	69.1	3.2	8.9	157

i. Which country stands in better HDI rank than India?

ii. Which country has better life expectancy at birth than India in spite of low per capita income than India?

iii. What are the reasons to better life expectancy at birth in spite of low per capita income?

iv. What are main component in HDI?

3. Read the following table and answer the below questions.

Table: 1 Distribution of Workers in India, 2009-2010 (%)

Sector	Place of Residence		Sex		All workers
	Rural	Urban	Male	Female	
Agriculture Sector	68	8	47	69	53
Industry Sector	17	34	34	16	22
Services Sector	15	58	19	15	25
Total	100	100	100	100	100

a) Most of the urban workers work in which sectors?

b) Most of the women workers work in which sector?

c) What is the share of rural works in service sector?

d) Which sector provided highest employment for all workers?

4. Read the following pie chart and make pie chart on it.

Table 2 Contribution of organised and unorganised sectors

Sector	Contribution (% of total)	
	Employment	Gross Domestic Product
Organised	8	50
Unorganised	92	50
Total	100	100

5.

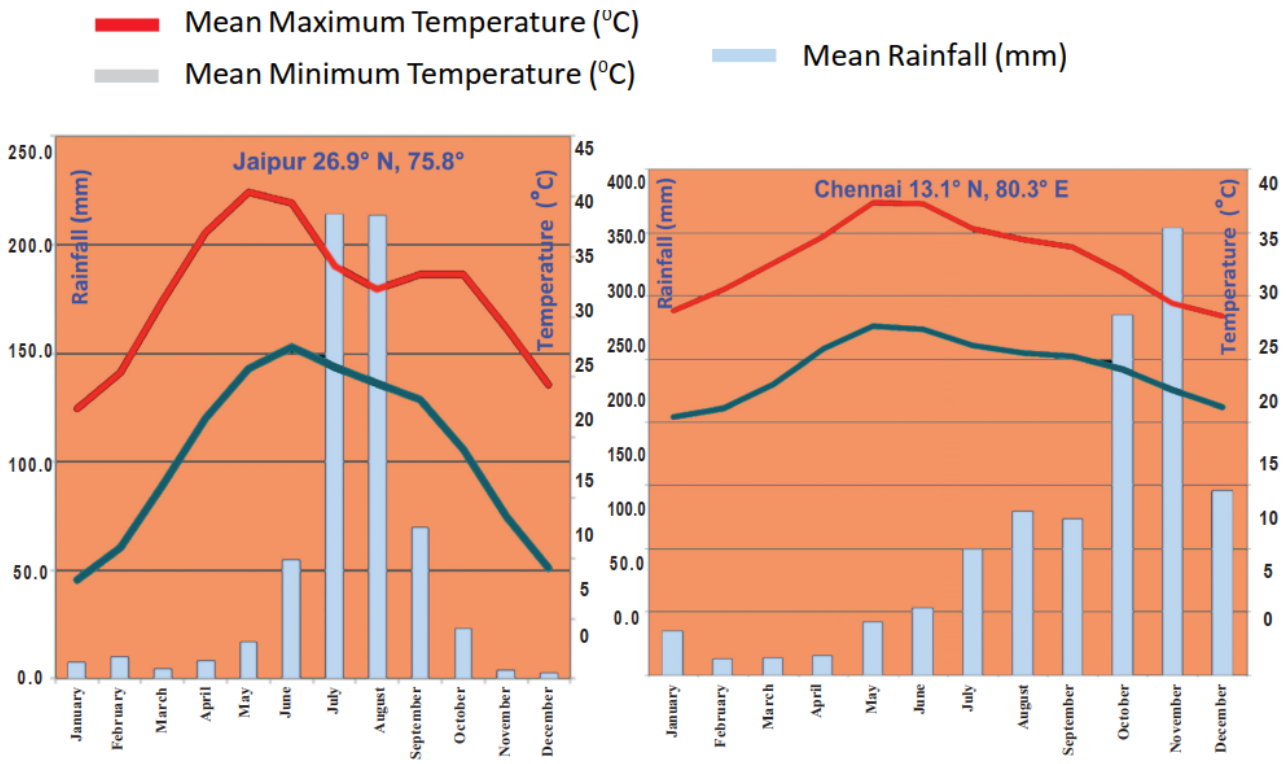

Read the following climographs and answer the below questions.

a) Which are the hottest months in Jaipur?
b) Which month receives high rainfall in Chennai?
c) What is the difference in receiving rainfall between Chennai and Jaipur?

d) Why, Chennai recorded similar temperatures throughout the year?

6.

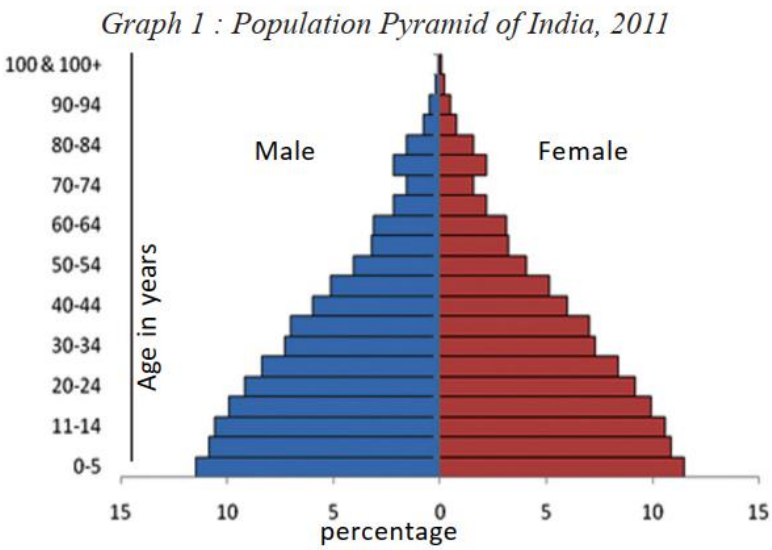

Read the following pyramid graph and answer the below questions.

a) From the age pyramid above identify a rough estimate of the percentage of children in the population.

b) From the age pyramid above identify a rough estimate of the percentage of Aged people in the population.

7.

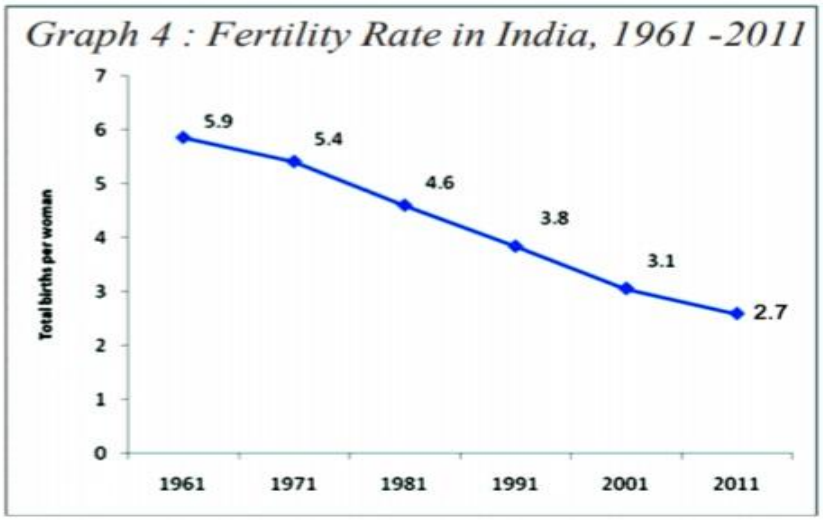

Read the following LineGraph and answer the below questions.

a) Highest fertility rate record in which year?

b) What is the trend of fertility rate?

c) In 2011, fertility of India?

8.

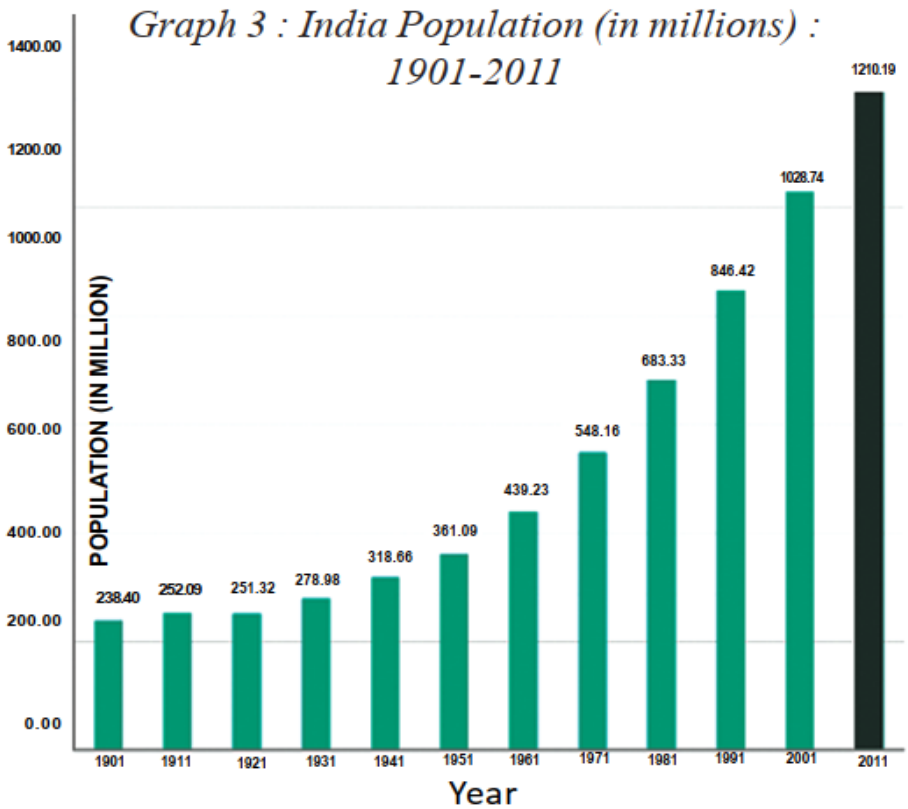

Read the following Bar Graph and answer the below questions.

a) In which year population decreased compare with previous year?

b) How much population record in 2011?

c) When was first census conducted after Independence?

d) What is the trend of population after independence?